Class 1(Maths)
C.A.E.H.S(Primary sec)
Lesson 6-Worksheet 2(Division)

Find the number of groups and show in terms of repeated subtraction and division.

1)

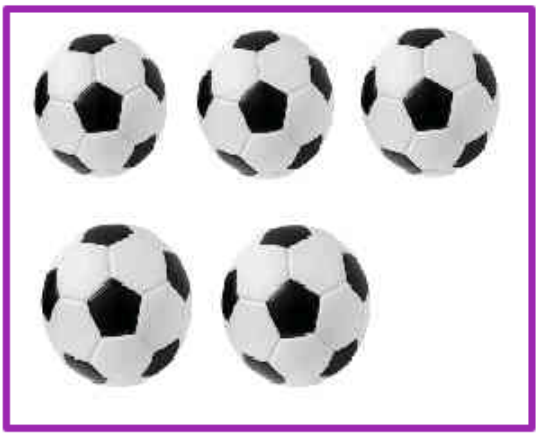

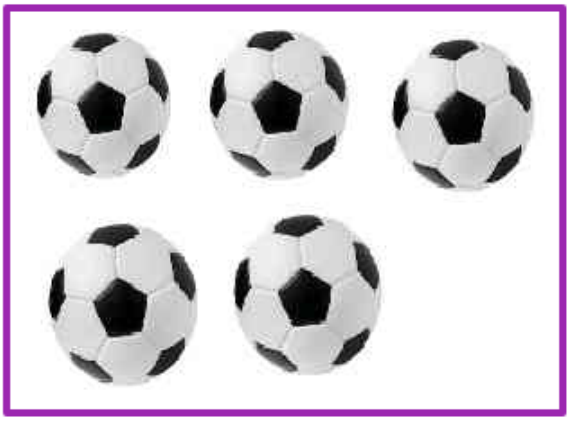

10 balls to be put in groups of 2 each

10-2=8
8-2=6
6-2=4
4-2=2
2-2=0

So there are 5 balls in 2 groups each.

---

2)

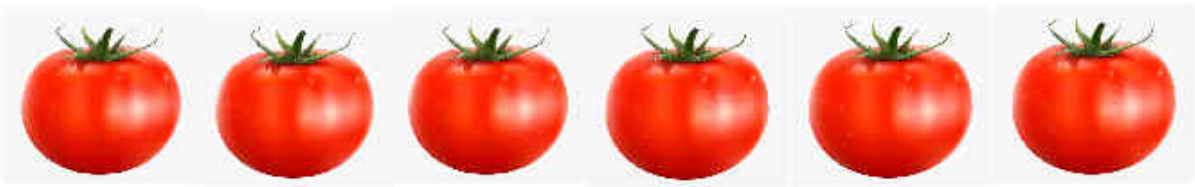

6 tomatoes to be put in groups of 3 each

3)

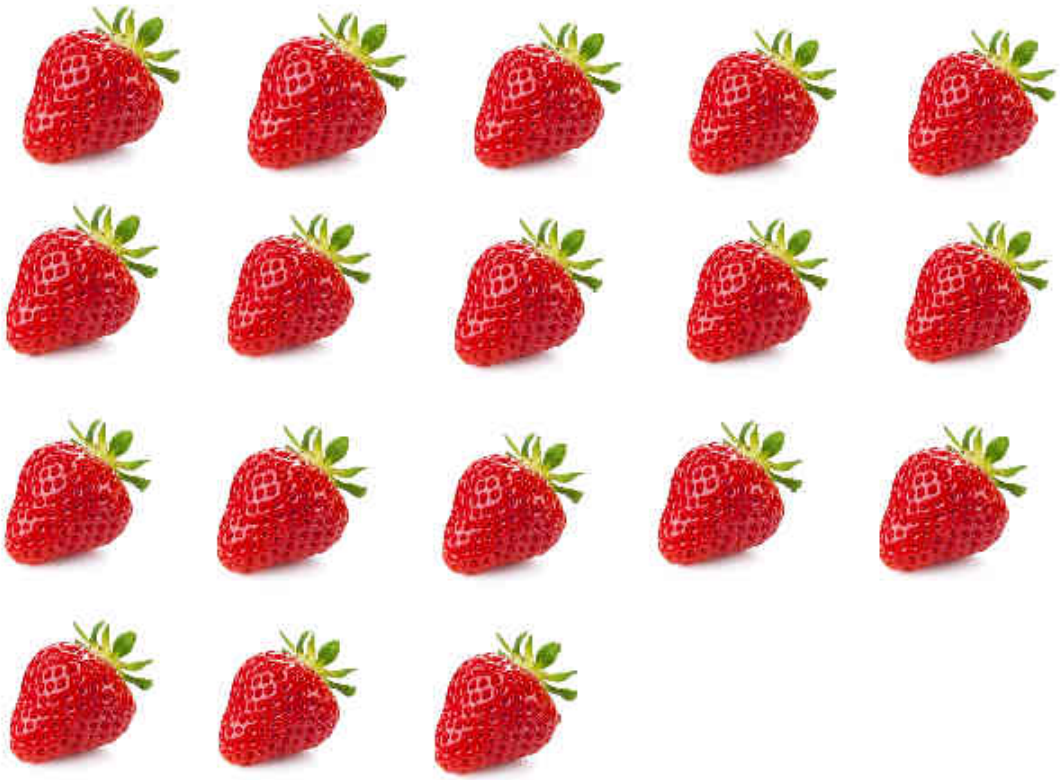

18 strawberries to be put in pairs of 2 each.

4)

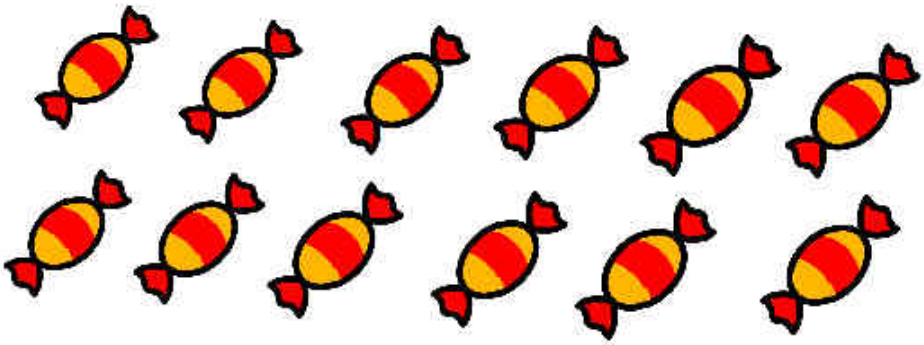

12 candies to be put in groups of 4 each

5)

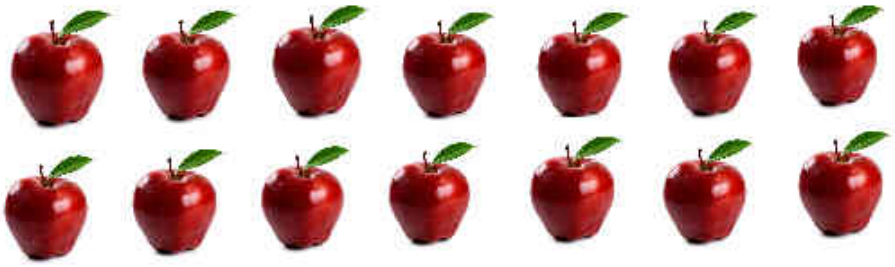

14 apples to be put in groups of 7 each

6)

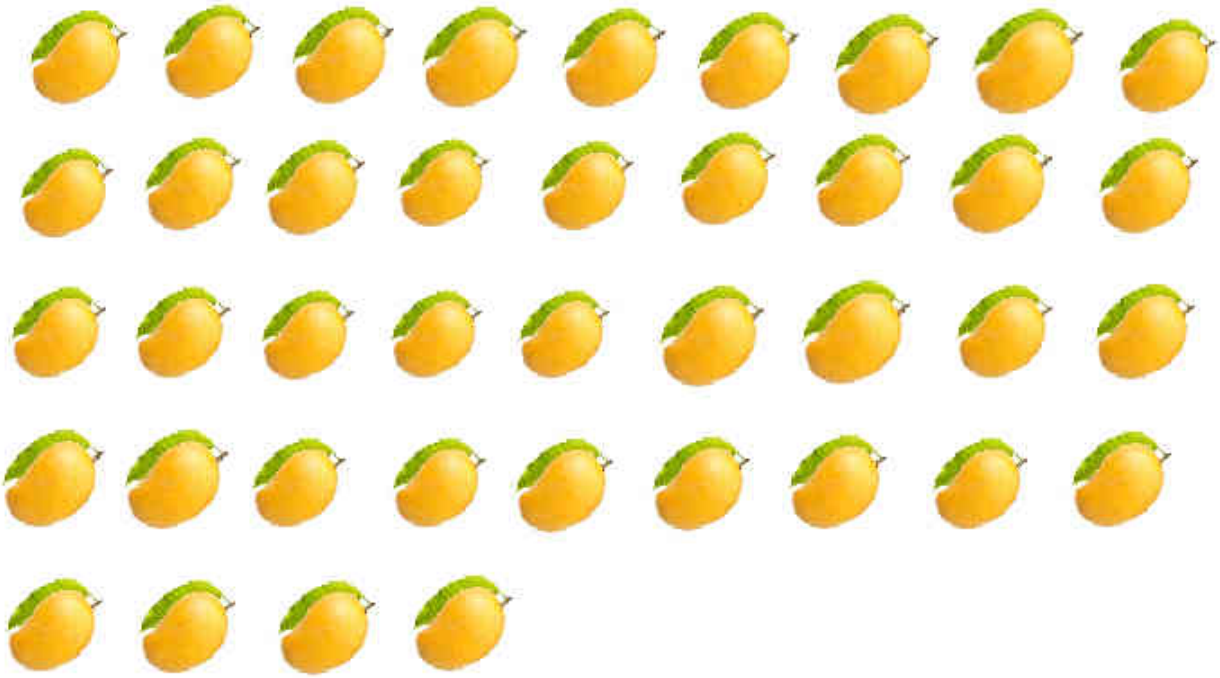

40 mangoes to be put in groups of 10 each

Group the objects and write the repeated subtraction and division in the box provided.Sum no.1 has been done for you.Staple the worksheet in maths copy.

Maths H.W-Maths book Pg 87.Answers will be given in next class.

Class 1(Maths)

C.A.E.H.S(Primary sec)

Answers of worksheet 1(File 10)

Put an equal number of items in each bag:-

1) Put 10 candies in 2 bags

Ans 1)

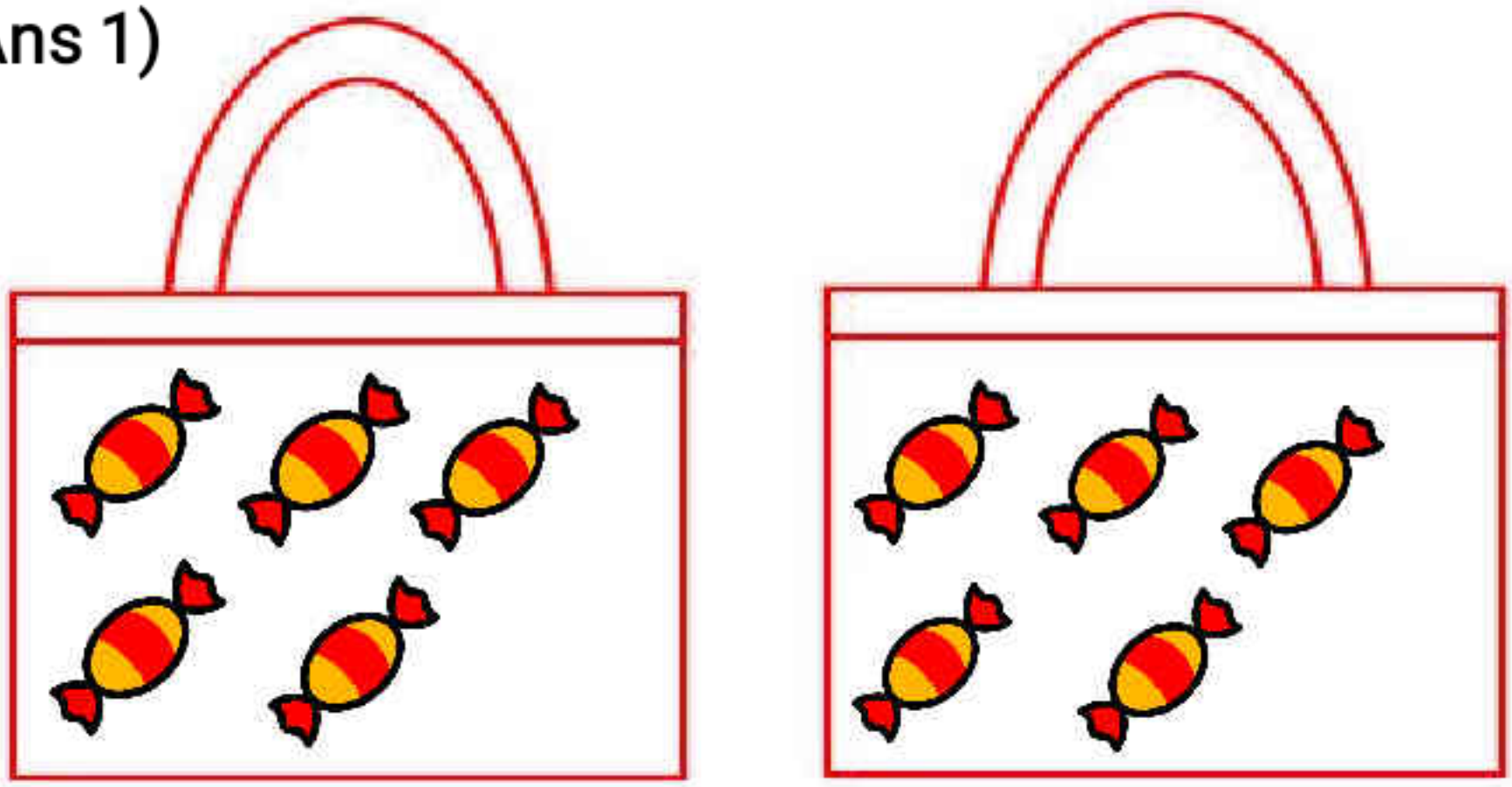

---

2)

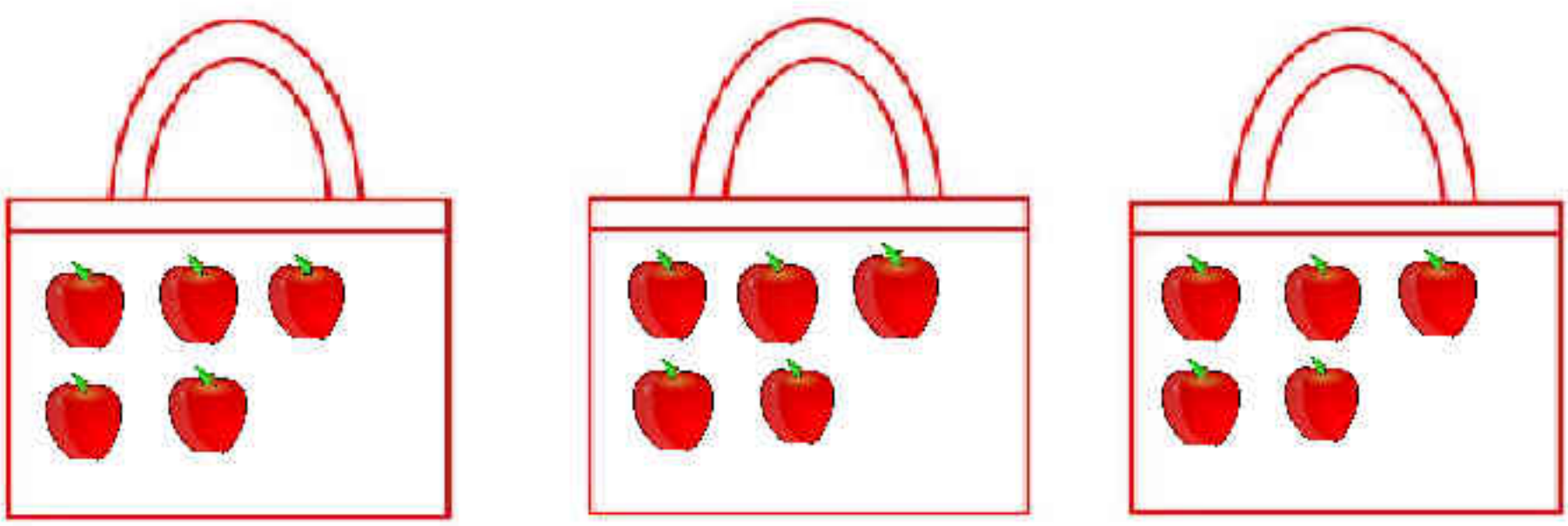

Put 15 apples in 3 bags

---

3)

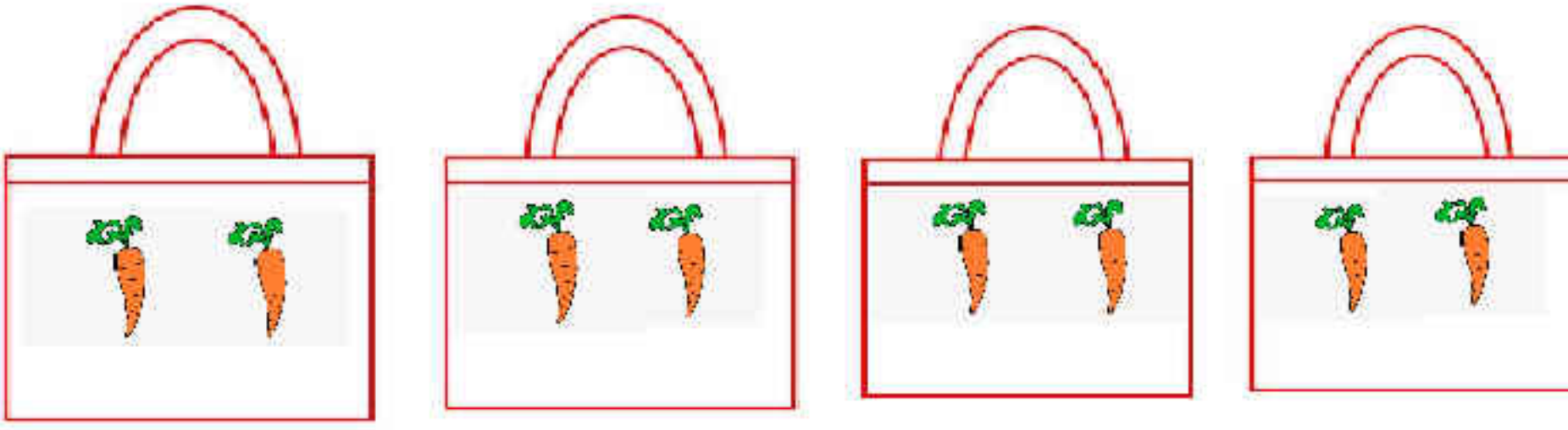

Put 8 carrots in 4 bags

4)

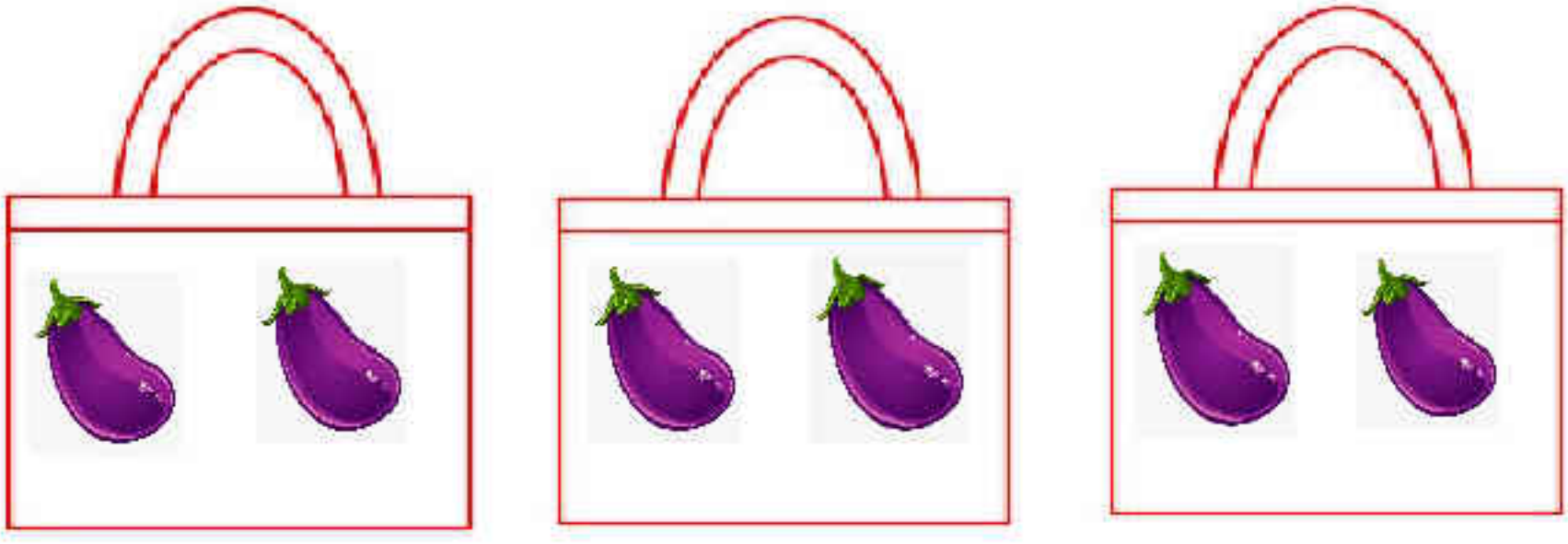

Put 6 brinjals in 3 bags

5)

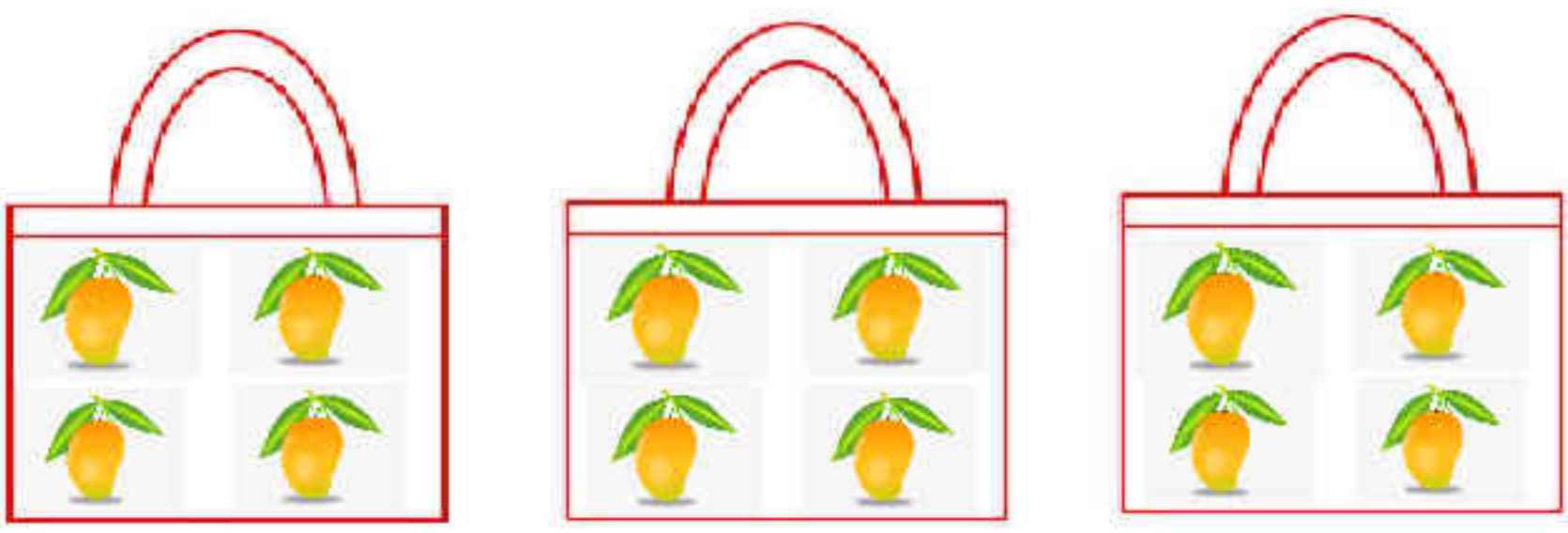

Put 12 mangoes in 3 bags

6)

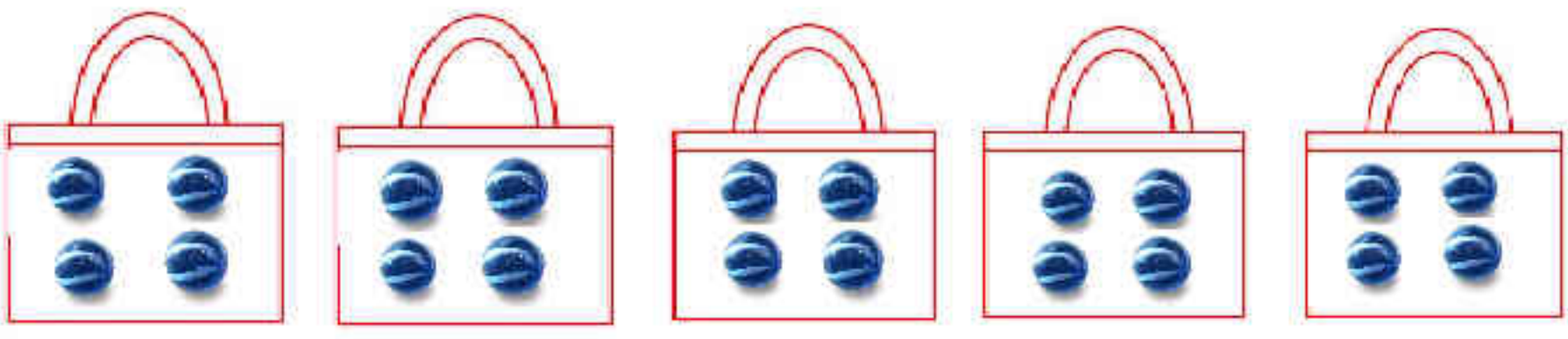

Put 20 marbles in 5 bags

7)

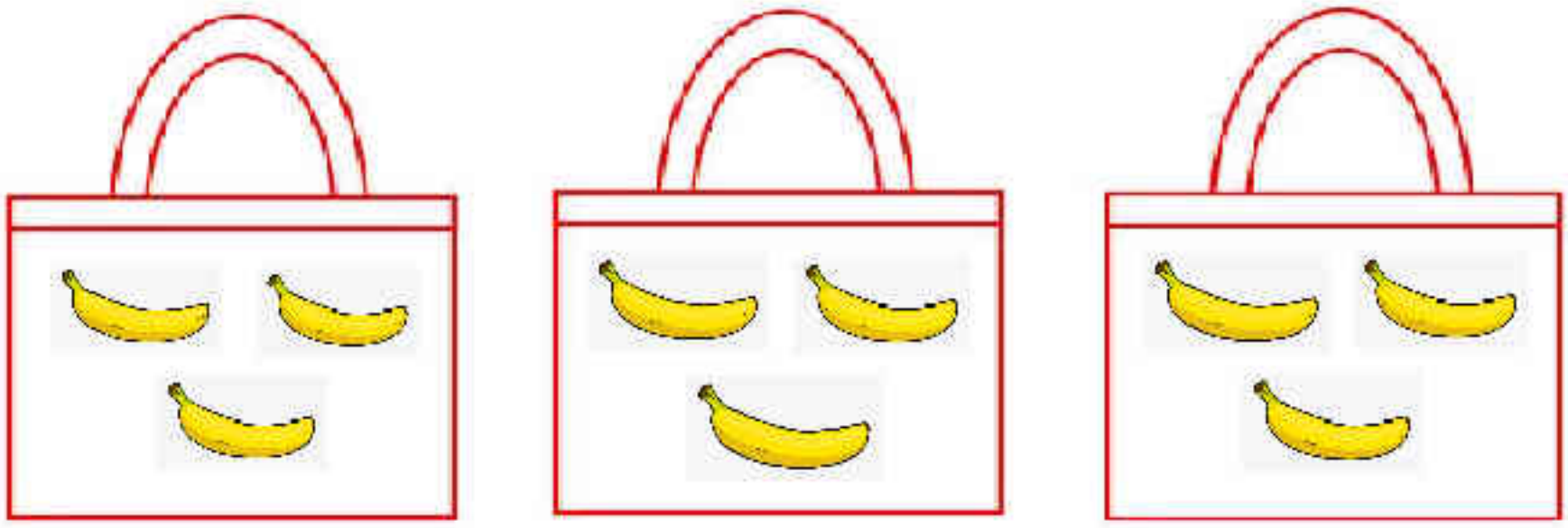

Put 9 bananas in 3 bags

8)

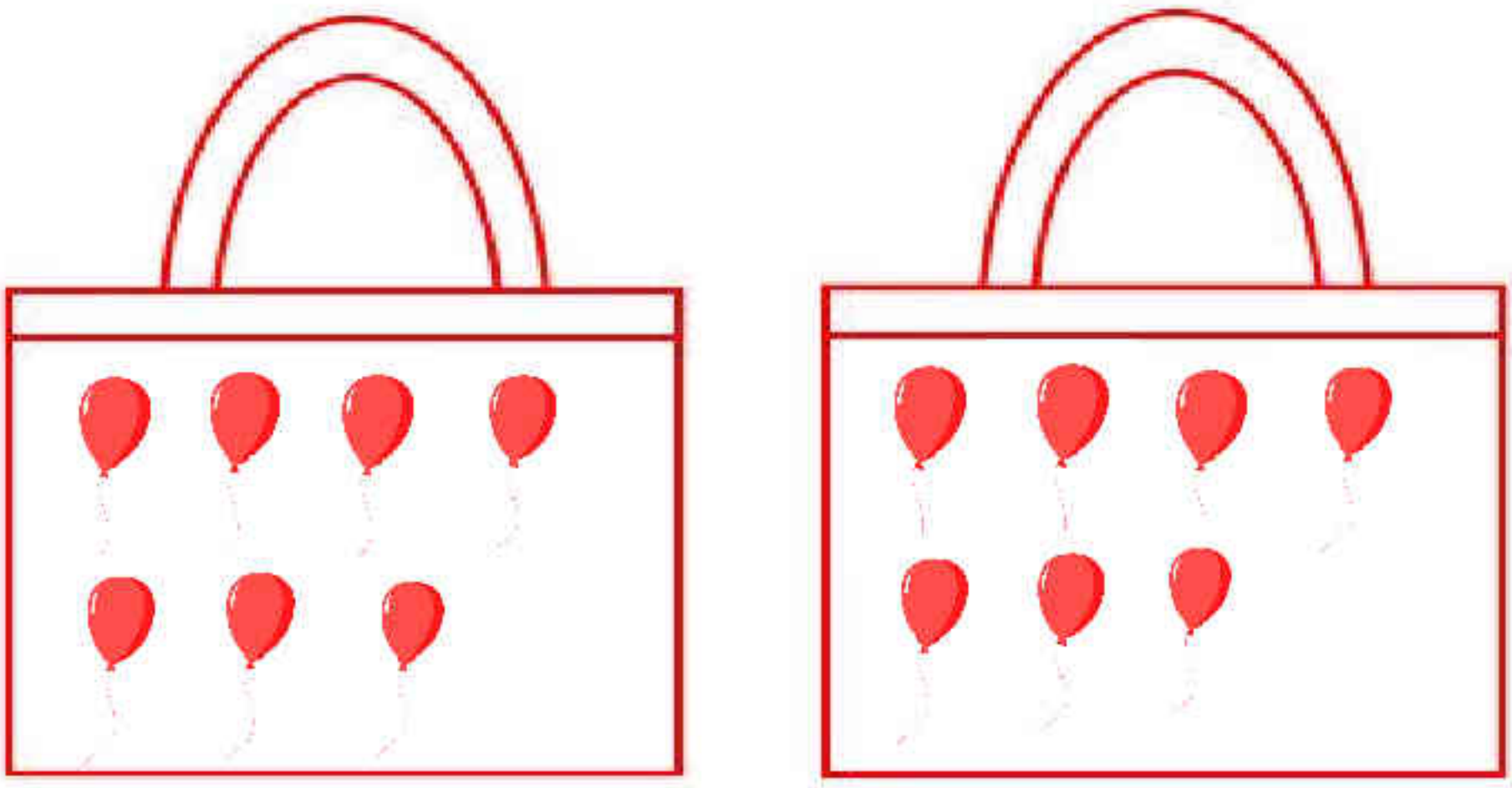

Put 14 balloons in 2 bags

H.W

1. Put an equal number of marbles in each bag.

Put 15 marbles in 3 bags.

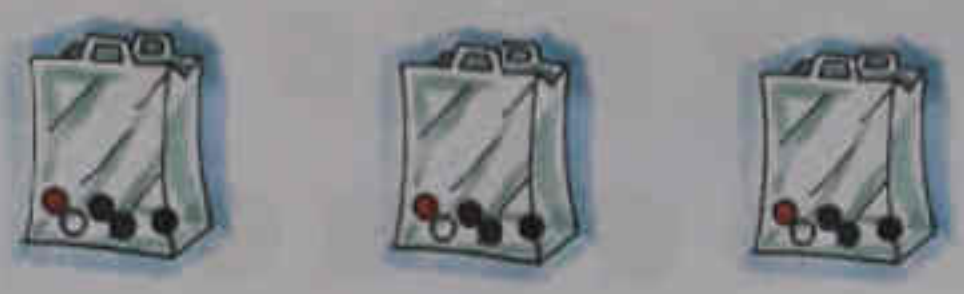

Put 6 marbles in 2 bags.

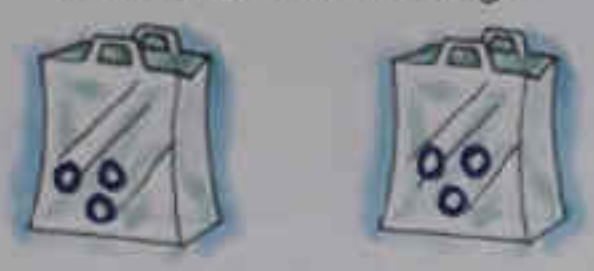

Put 9 marbles in 3 bags.

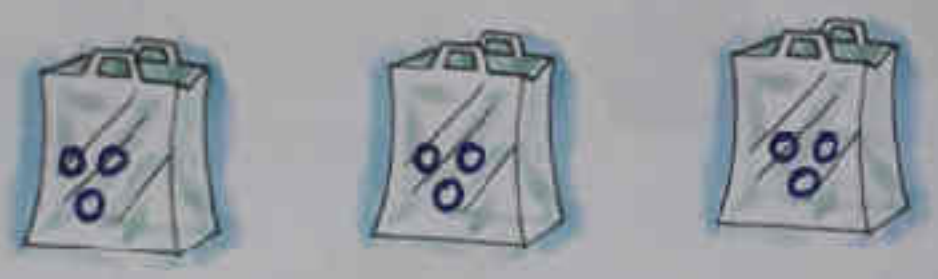

Put 10 marbles in 5 bags.

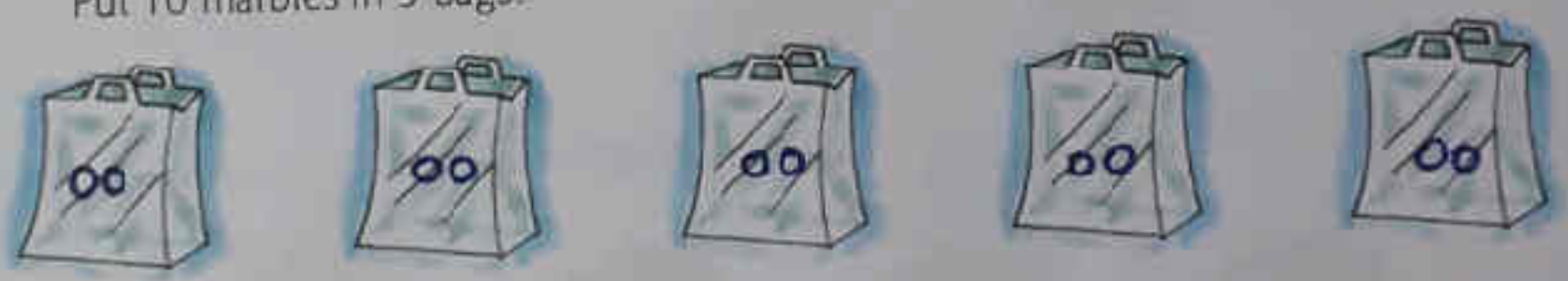

Put 15 marbles in 5 bags.

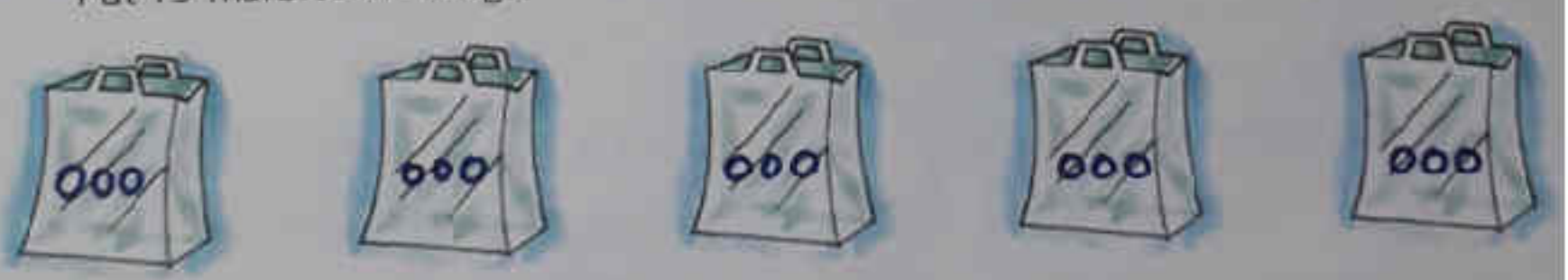

Answers of Math File 10(H.W on Ch 6-Division)

Maths book Pg 86(1).