Class 1(Maths),2020
C.A.E.H.S(Primary sec)
Worksheet 1(Lesson 10-Money)-File 3

A)Write the value in the box:-(mention the units)

a) 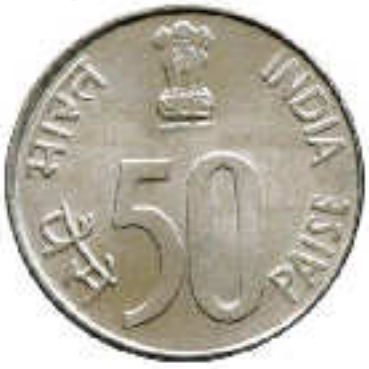

— 50 p

b) 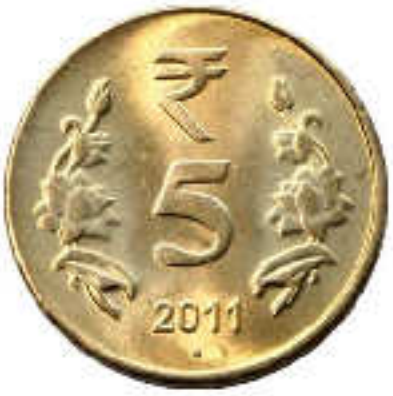

—

c) 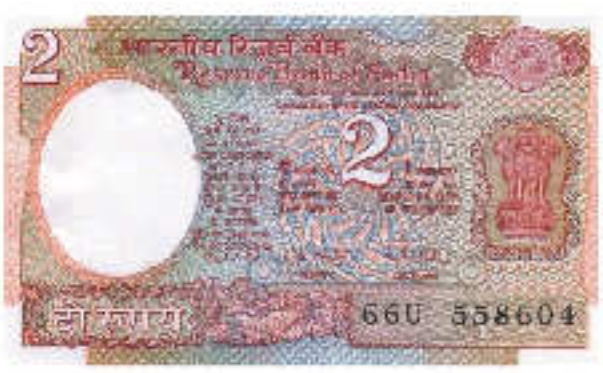

—

d) 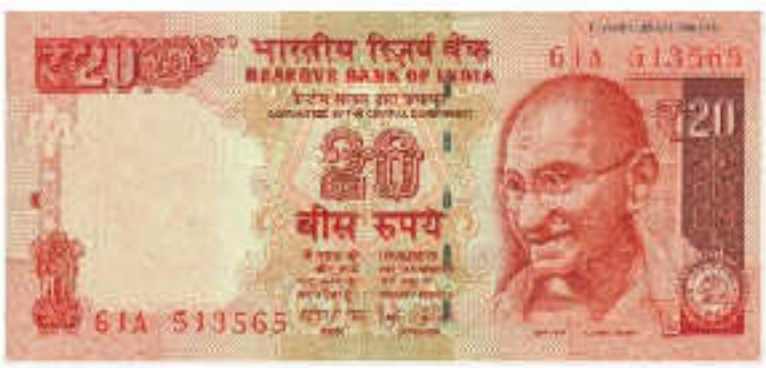

—

e) 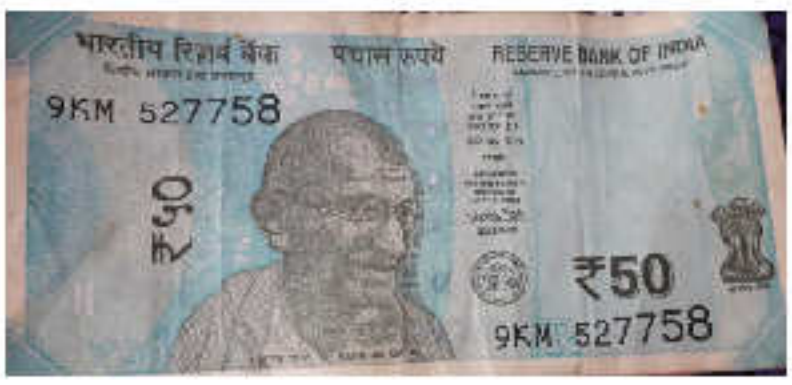

—

f) 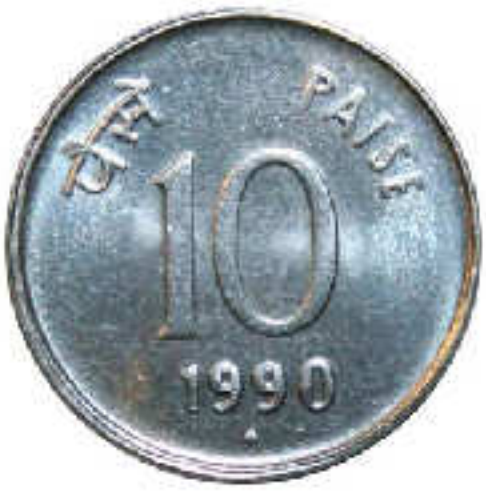

—

g) 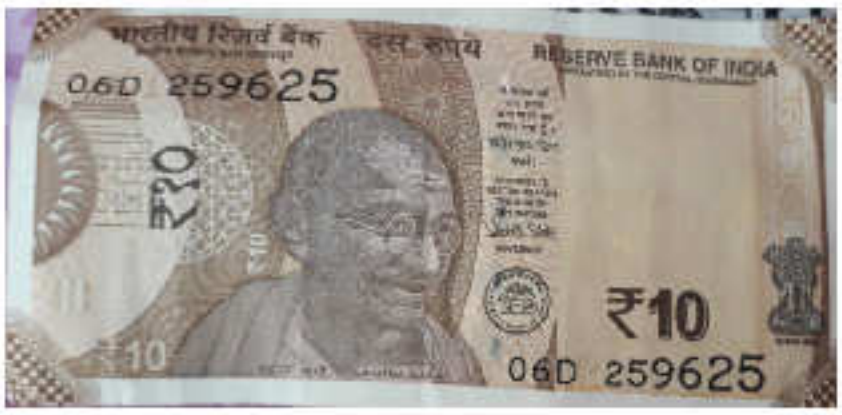

—

h) 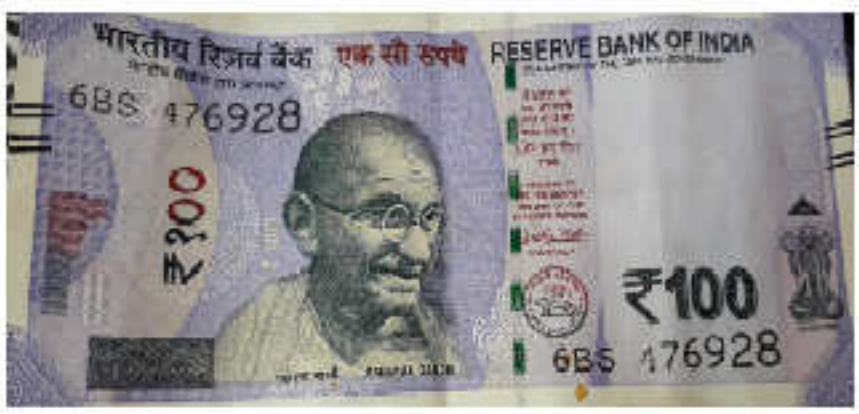

—

<u>Maths H.W-Maths book Pg 121(2,3,4)</u>
<u>Answers of worksheets and H.W will be given in next class.</u>

Class 1(Maths),2020
C.A.E.H.S(Primary sec)
Worksheet 2(Lesson 10-Money)-File 3

B) Fill in the boxes:-(mention the units)

a) 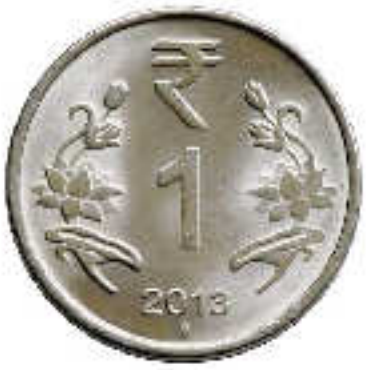

+ 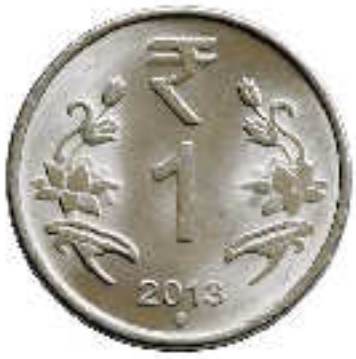

= 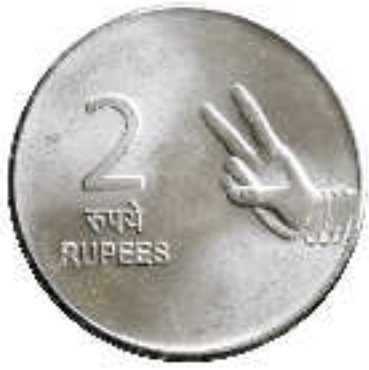

b) 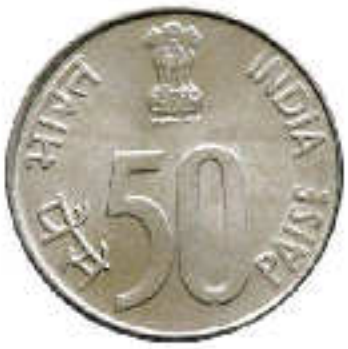

+ 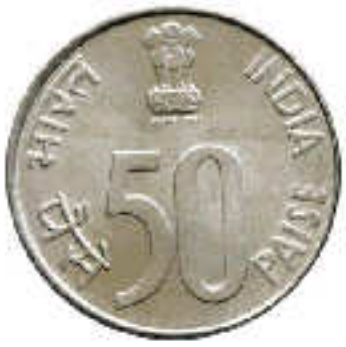

= 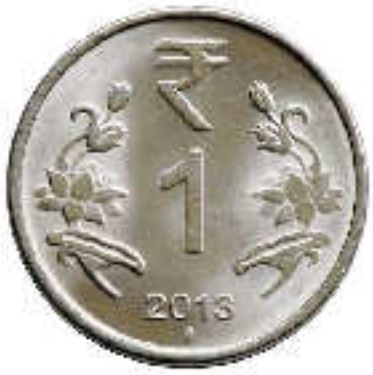

c) 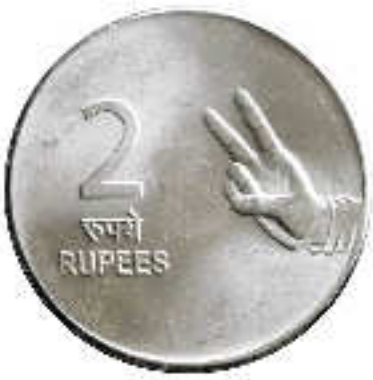

+ 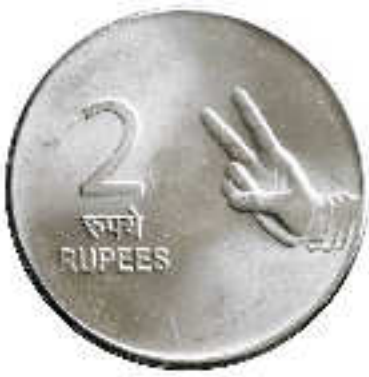

+ 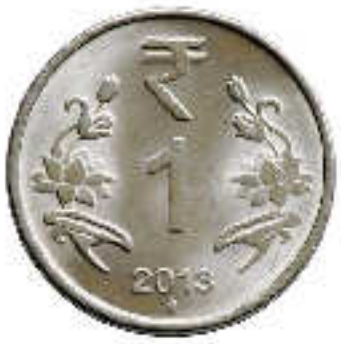

= 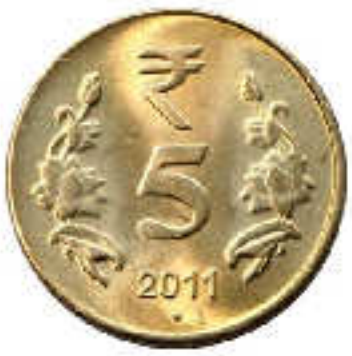

d) 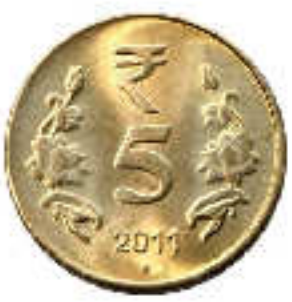

+ 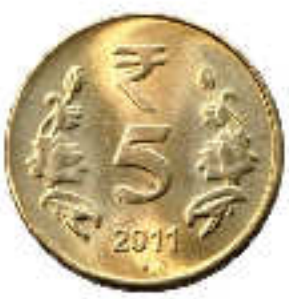

= 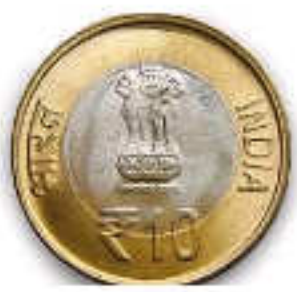

e) 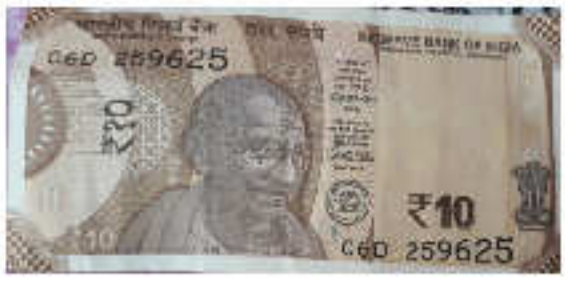 + 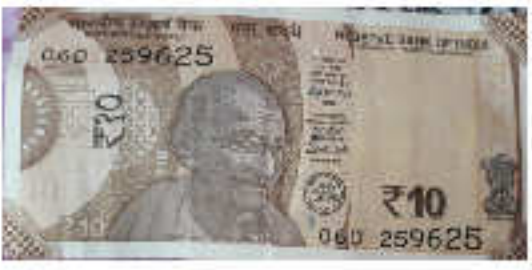 = 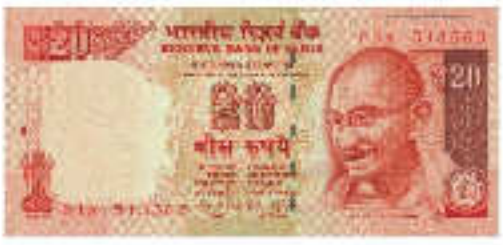

f) 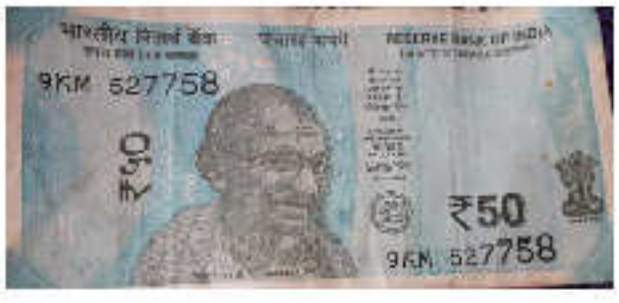 + 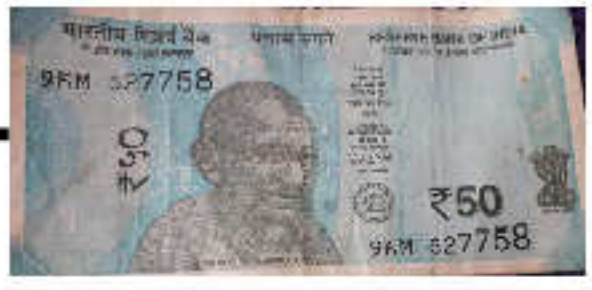 = 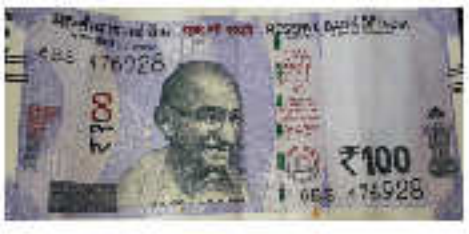

Do the worksheets in the maths copy.

Maths H.W(Book Pg 125(1),127(1).
Answers of worksheets and H.W will be given in the next class.

Class 1(Maths),2020
C.A.E.H.S(Primary sec)
Worksheet 3(Lesson 10-Money)-File 3

Fill in the blanks(write in figures with units)

1) Twenty-five paise=_____25p_____

2) Forty-seven rupees=_____

3) Ten paise=_____

4) Thirty-two rupees=_____

5) Fifty-rupees=_____

6) Fifty-paise=_____

7) Seventy-rupees=_____

8) Twenty paise=_____

9) Seventy-five paise=_____

10) Thirty-nine rupees=_____

Sum no.1 has been done for you.

Answer of worksheet will be given in next class.